Exercises - Graphing Inequalities in Two Variables

1

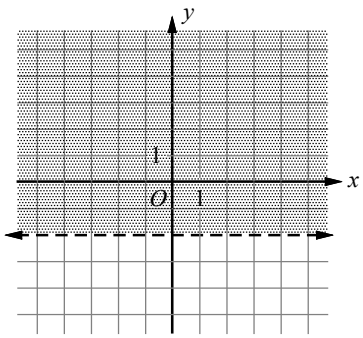

Which of the following inequalities represents the graph above?

A) $x > -2$

B) $x < -2$

C) $y > -2$

D) $y < -2$

2

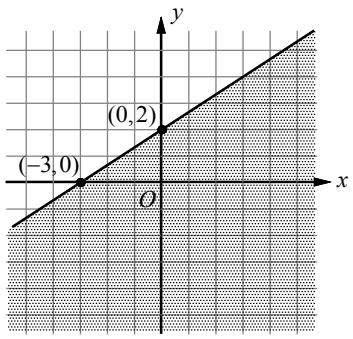

Which of the following inequalities represents the graph above?

A) $2y - 3x \geq 6$

B) $2y - 3x \leq 6$

C) $3y - 2x \geq 6$

D) $3y - 2x \leq 6$

3

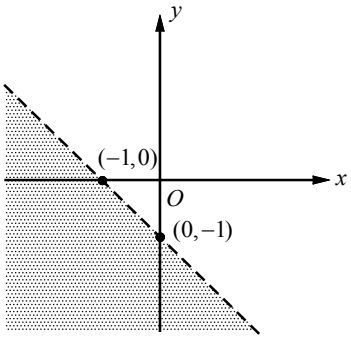

Which of the following inequalities represents the graph above?

A) $x + y < -1$

B) $x + y > -1$

C) $x + y \leq -1$

D) $x + y \geq -1$

4

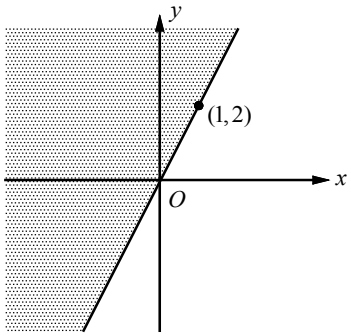

Which of the following inequalities represents the graph above?

A) $2x - y \geq 0$

B) $2x - y \leq 0$

C) $x - 2y \geq 0$

D) $x - 2y \leq 0$